Welche Struktur benötigt wieviele Wassermoleküle?

Grundstruktur	Ringe	1 Lage	3 Lagen	4 Lagen	5 Lagen
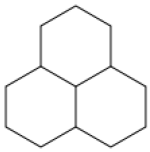	3	13	39	48	57
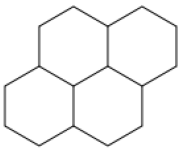	4	16	48	64	80
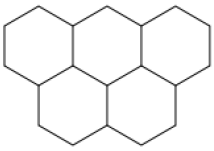	5	19	57	76	95
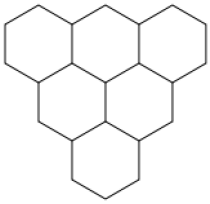	6	22	66	88	110
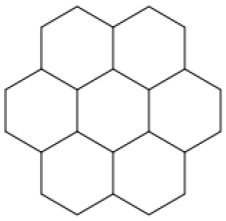	7	24	72	96	120